5p

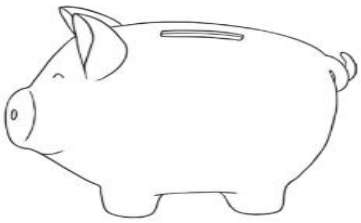

7p

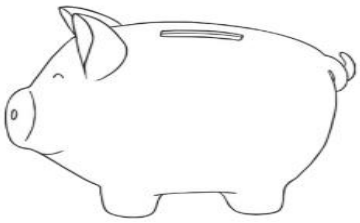

8p

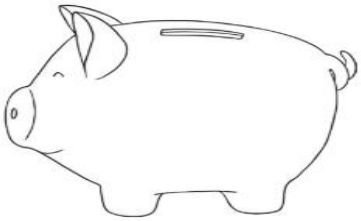

11p

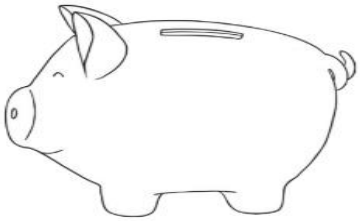

16p

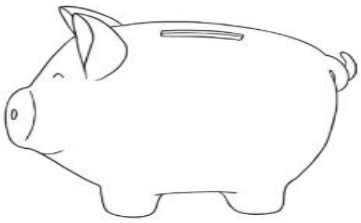

20p

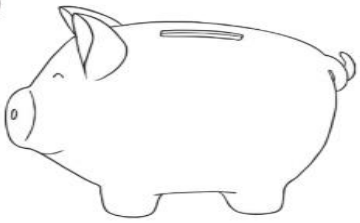

How Much Do the Ice Creams Cost?

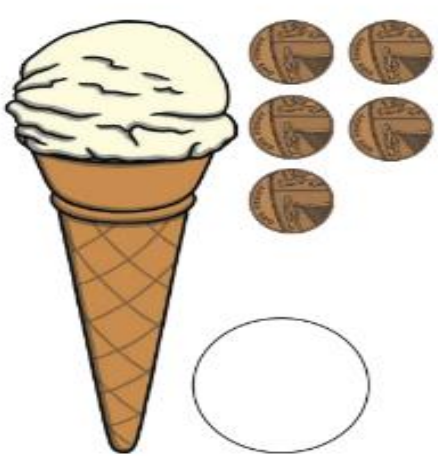

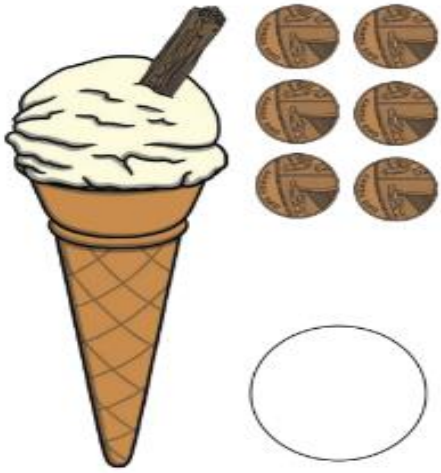

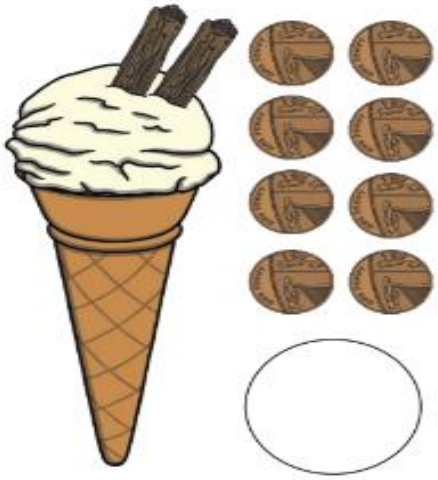

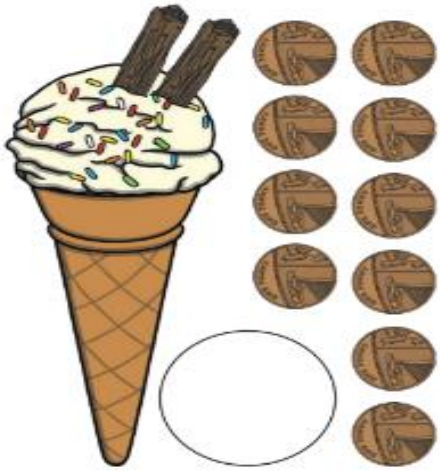

How much does each ice cream cost? Look at the coins and write the total amount in the circle.